Date: _____ Name: _____

Fractions - Halves

Color one half (1/2) of each shape.

1)

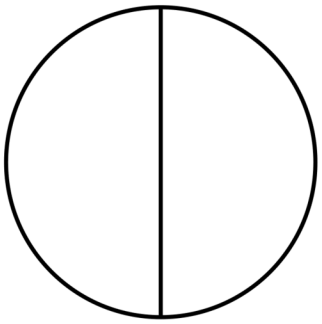

2)

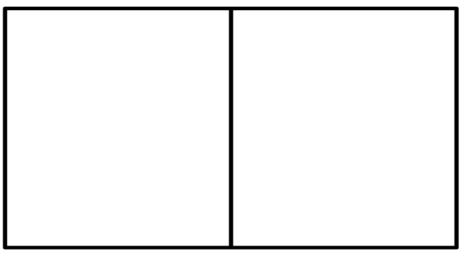

3)

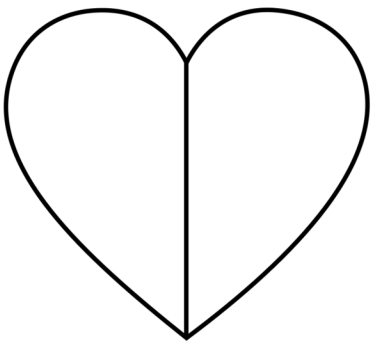

4)

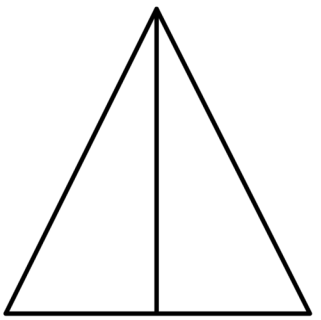

5)

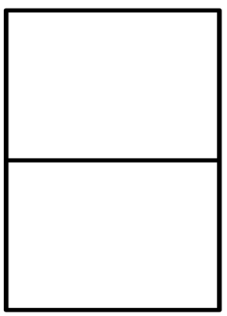

6)

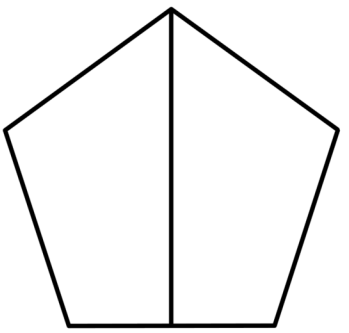

7)

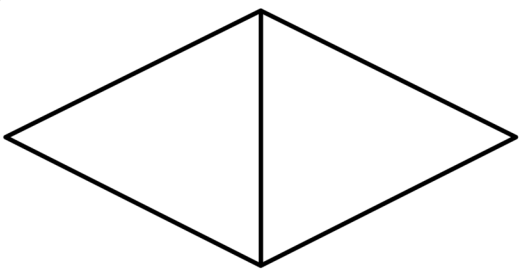

8)

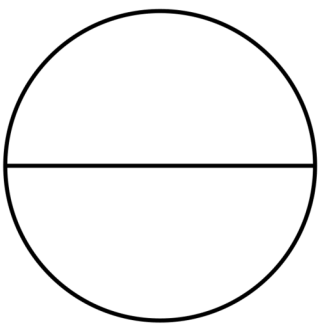