Date: _____ Name: _____

Fractions - Thirds

Color one third (1/3) of each shape.

1)

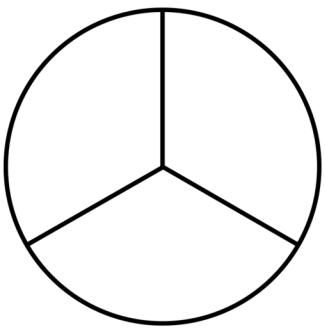

2)

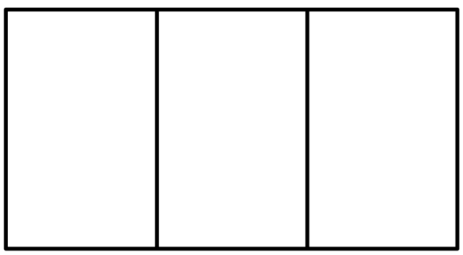

3)

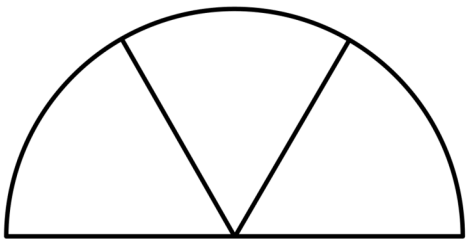

4)

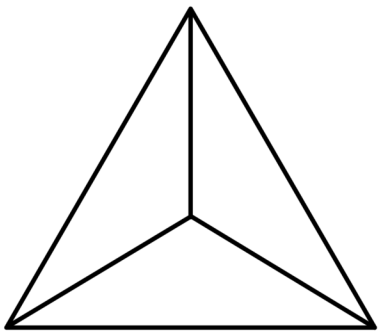

5)

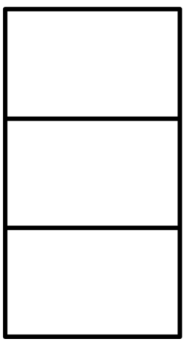

6)

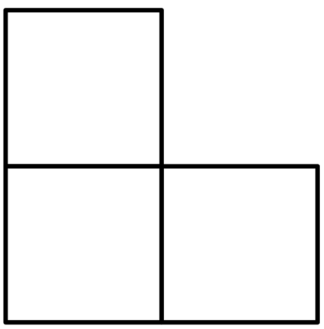

7)

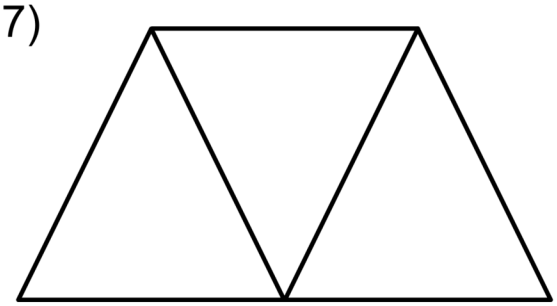

8)

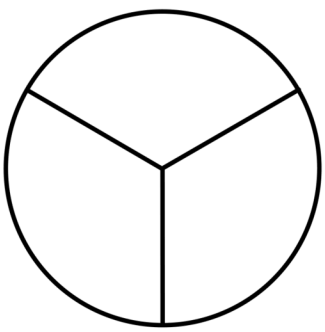