Date: _____ Name: _____

Visualizing & Writing Fractions - Sheet 1

What is the fraction of the shaded part? The first one is done for you.

1) 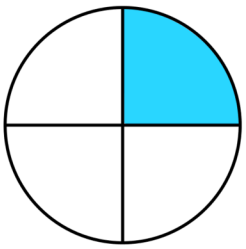 $\frac{1}{4}$

2) 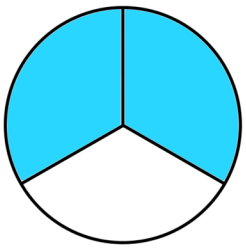 _____

3) 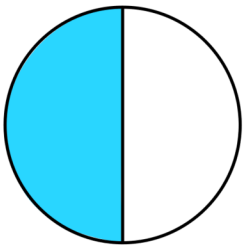 _____

4) 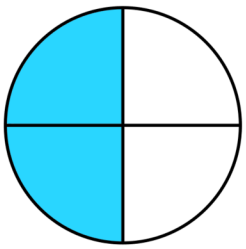 _____

5) 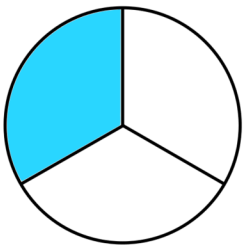 _____

6) 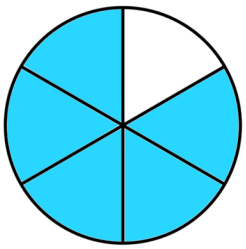 _____

7) 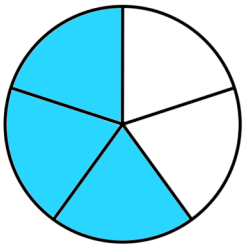 _____

8) 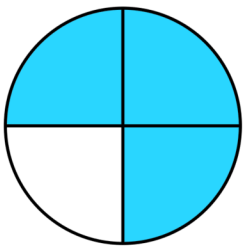 _____

9) 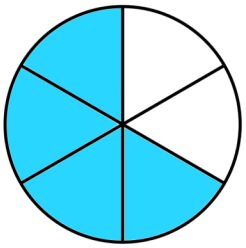 _____

10) 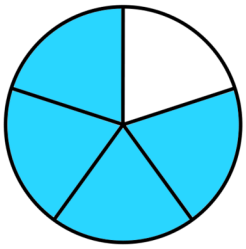 _____